Name: _____ Date: _____

Use the models to find the sum of 0.46 and 0.7.

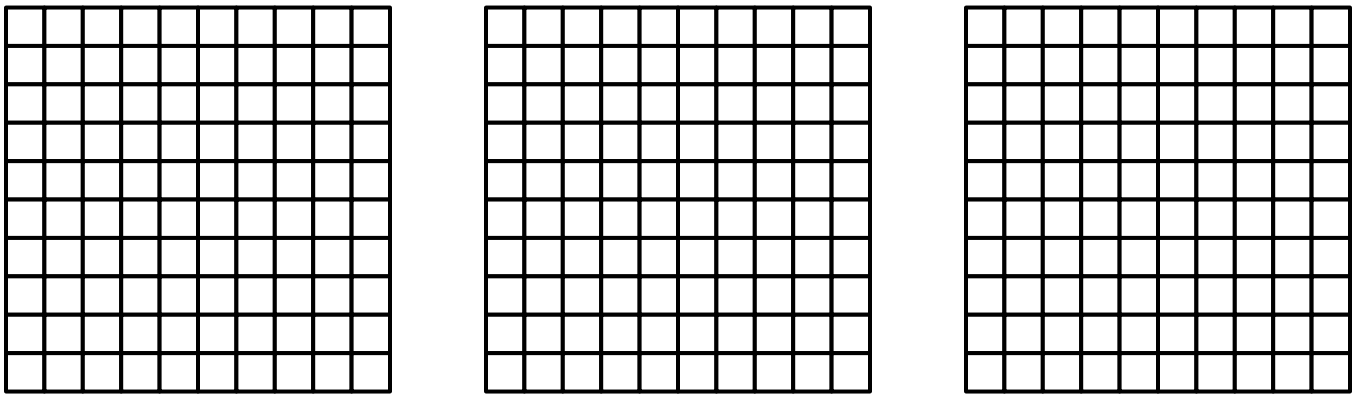

Use the models to find the sum of 0.6 and 0.82.

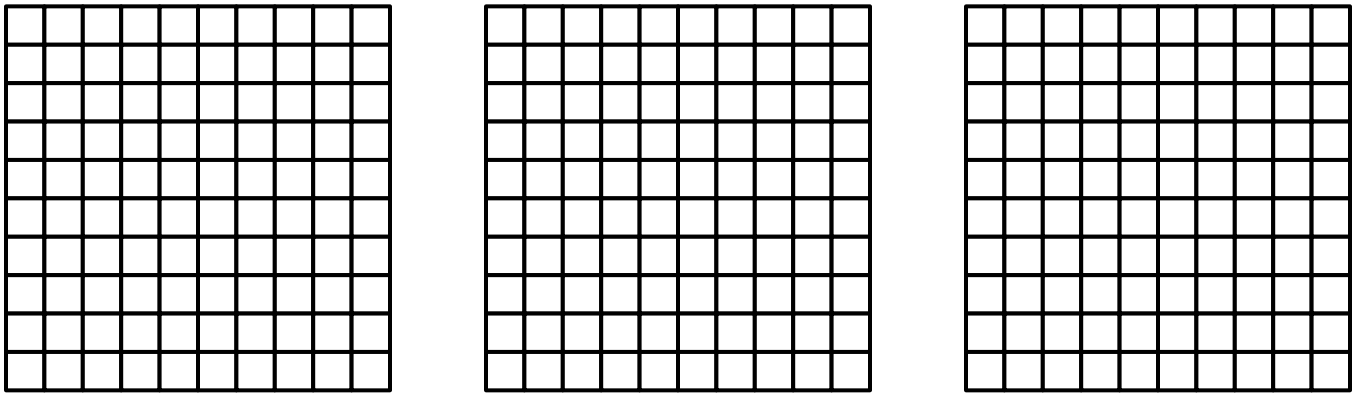

Use the models to find the sum of 0.7 and 0.6.

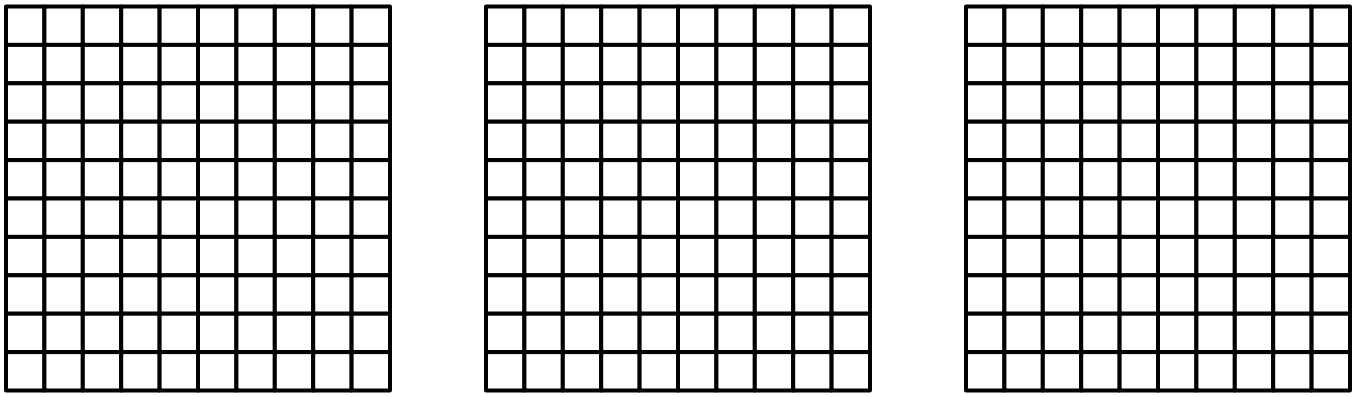

Big Idea #31: Addition with decimals • Task 31B

Retrieved from the companion website for *Mine The Gap for Mathematical Understanding: Common Holes and Misconceptions and What to Do About Them, Grades 3-5* by John SanGiovanni. Thousand Oaks, CA: Corwin, www.corwin.com. Copyright © 2017 by Corwin. All rights reserved. Reproduction authorized only for the local school site or nonprofit organization that has purchased this book.