Name: _____ Date: _____

Place the fraction in the box on the number line.

$5\frac{3}{4}$

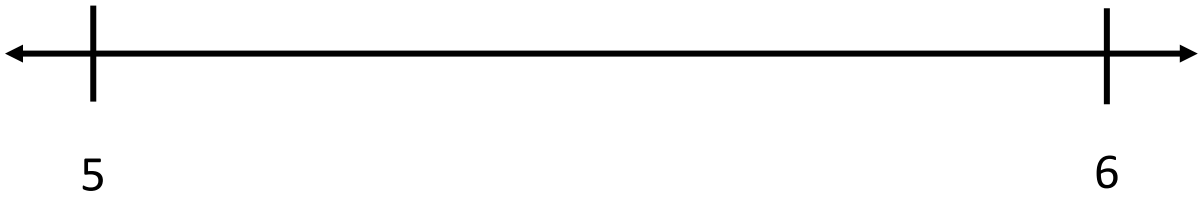

$5\frac{3}{4}$

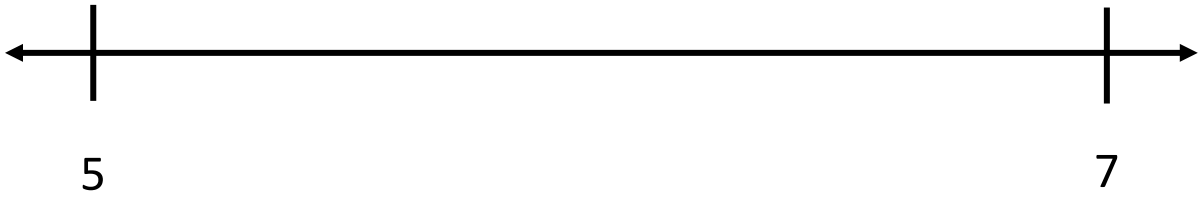

$5\frac{3}{4}$

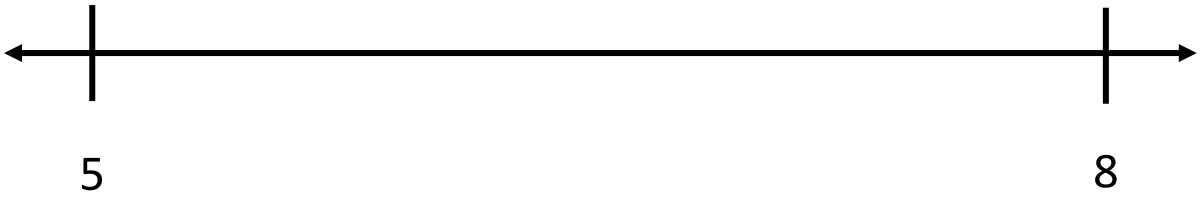

$5\frac{3}{4}$

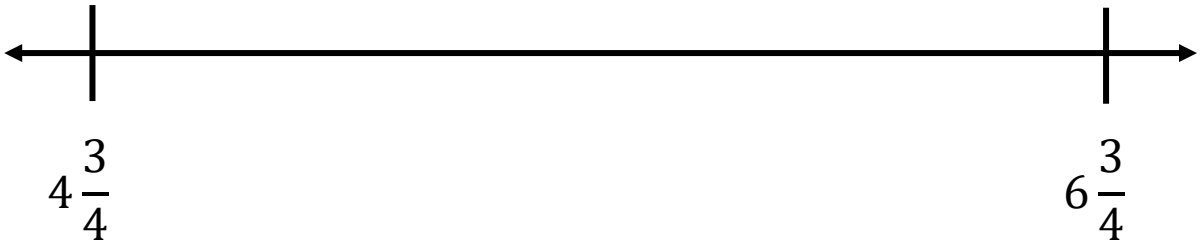

Big Idea #20: Fractions Greater than one on a number line • Task 20A

Retrieved from the companion website for *Mine The Gap for Mathematical Understanding: Common Holes and Misconceptions and What to Do About Them, Grades 3-5* by John SanGiovanni. Thousand Oaks, CA: Corwin, www.corwin.com. Copyright © 2017 by Corwin. All rights reserved. Reproduction authorized only for the local school site or nonprofit organization that has purchased this book.