Name: _____ Date: _____

Look carefully at the endpoints. Place each fraction on the number line.

$\frac{3}{4}$

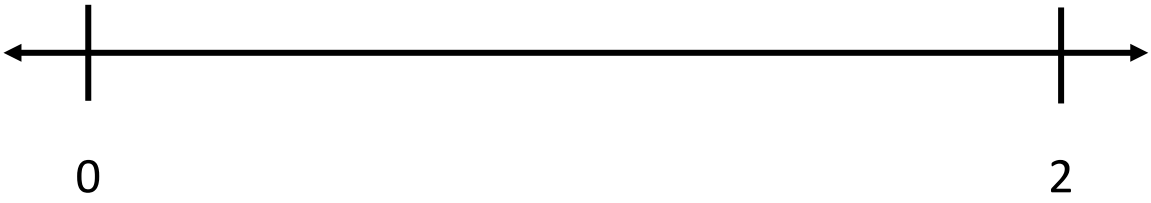

$\frac{1}{8}$

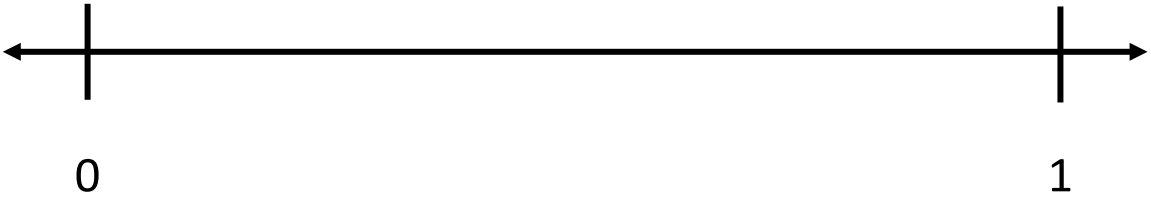

$\frac{2}{3}$

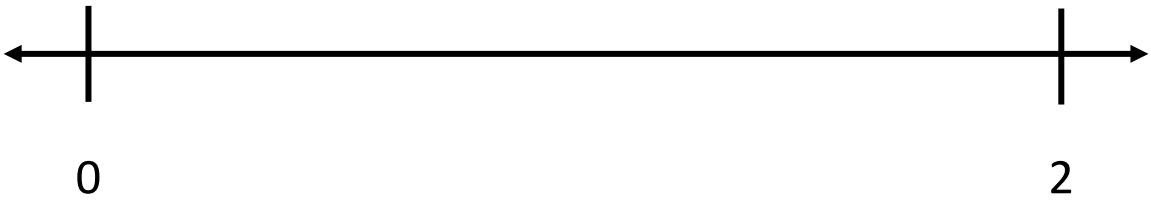

$\frac{4}{4}$

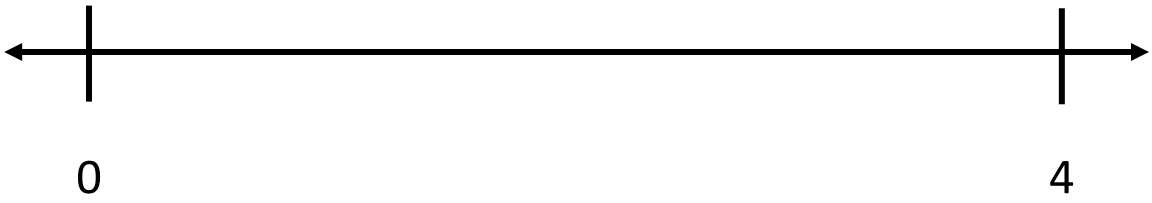

Big Idea #19: Fractions on a Number Line • Task 19C

Retrieved from the companion website for *Mine The Gap for Mathematical Understanding: Common Holes and Misconceptions and What to Do About Them, Grades 3-5* by John SanGiovanni. Thousand Oaks, CA: Corwin, www.corwin.com. Copyright © 2017 by Corwin. All rights reserved. Reproduction authorized only for the local school site or nonprofit organization that has purchased this book.