Name: _____ Date: _____

The • shows where the fraction belongs on the number line.
Show where 1 belongs on the number line.

$\frac{1}{2}$

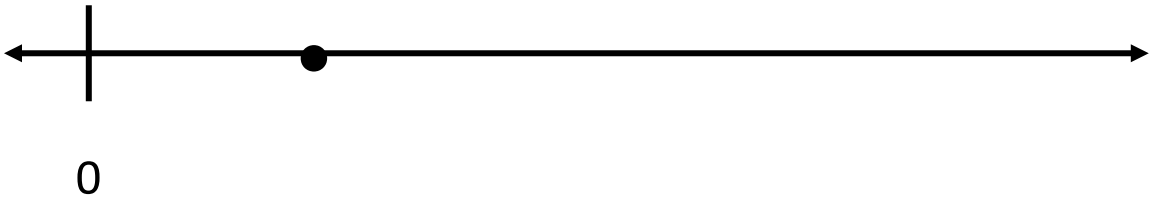

$\frac{1}{3}$

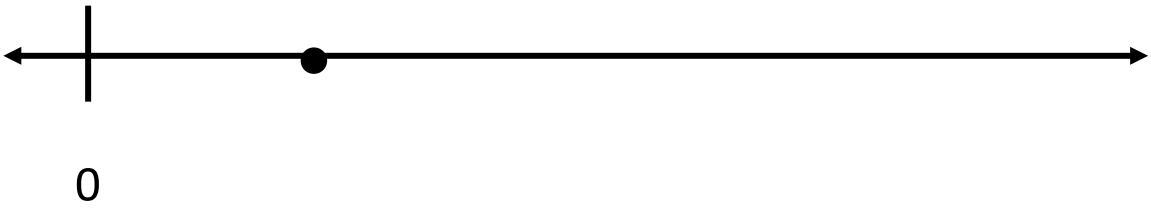

$\frac{1}{4}$

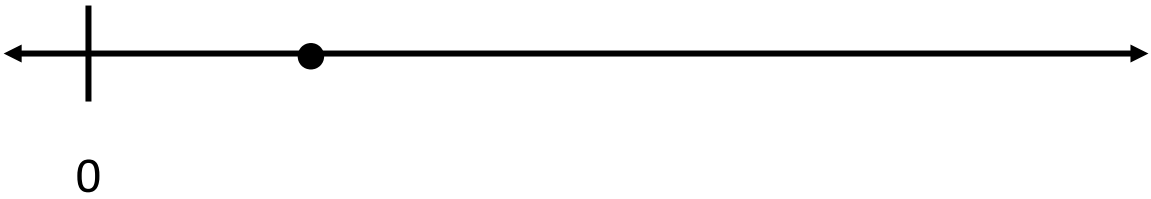

$\frac{2}{4}$

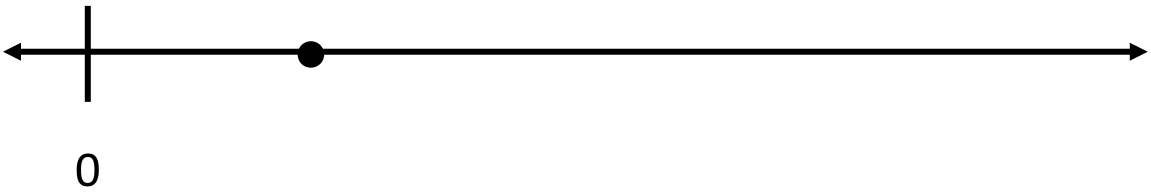

Big Idea #19: Fractions on a Number Line • Task 19B

Retrieved from the companion website for *Mine The Gap for Mathematical Understanding: Common Holes and Misconceptions and What to Do About Them, Grades 3-5* by John SanGiovanni. Thousand Oaks, CA: Corwin, www.corwin.com. Copyright © 2017 by Corwin. All rights reserved. Reproduction authorized only for the local school site or nonprofit organization that has purchased this book.