6.3 Pattern Block Values Recoding Sheet

If the green triangle has a value of $1, what is the relative value for each pattern block piece? Complete the table.

Pattern Block Piece	Value
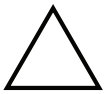	$1
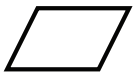	
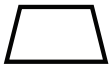	
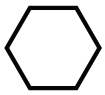	

Use pattern blocks to create figures that have a value of $12. Record your work below.

Retrieved from the companion website for *Mastering Math Manipulatives, Grades K-3: Hands-On and Virtual Activities for Building and Connecting Mathematical Ideas* by Sara Delano Moore and Kimberly Rimbey. Thousand Oaks, CA: Corwin, www.corwin.com. Copyright © 2022 by Corwin Press, Inc. All rights reserved. Reproduction authorized for educational use by educators, local school sites, and/or noncommercial or nonprofit entities that have purchased the book.